THE UNIVERSITY OF AUCKLAND

SECOND SEMESTER, 2006
Campus: City

COMPUTER SCIENCE

Algorithms and Data Structures

(Time allowed: ONE hour)

NOTE: Attempt *all* questions!

Put the answers in the boxes below the questions.

Marks for each question are shown just before each answer box.

Use of calculators is NOT permitted.

Section:	**A**	**B**	Total
Possible marks:	30	30	60
Awarded marks:			

SURNAME:

FORENAME(S):

STUDENT ID:

Student Name: _____ Student ID: _____

Section A: Analysis of algorithms

1. (a) Prove directly from the definition that if a and b are positive real constants, then $T(n) = an \ln n + b$ is $O(n^2)$,

$an \ln n + b \leq an^2 + bn^2 = (a+b)n^2$ for $n \geq 1$.

[5 marks]

(b) True or false: $n^{\log n}$ is in $O(\sqrt{n})$. Give full explanation.

[5 marks]

Student Name: _____ Student ID: _____

2. For each question, circle the (unique) correct answer. Note: correct answers score +1 point, incorrect ones -0.25 so the expected score for completely random guessing is 0.

   (a) When the entries $7, 4, 6, 1, 2, 3, 8, 5$ are successively inserted into an initially empty binary search tree, what is the height of the resulting tree?

A

   (b) Which of the following inputs will make the standard implementation of quicksort (always choose the leftmost element as the pivot) work the hardest?

C

   (c) Which of the following inputs will make the standard implementation of quicksort (always choose the leftmost element as the pivot) work the least?

D

   (d) When hashing with separate chaining is used, and the elements $1, 2, 3, 4, 5, 11, 12, 13, 21, 22, 31$ are inserted into an initially empty hash table of size 5 using the hash function $h(x) = 2x + 1 \mod 5$, what is the maximum chain size required?

E

   (e) If algorithm A has time complexity $\Theta(n \log n)$ and runs for 1000 ms on a problem of size 10000, about how long would you expect it to take to solve a problem of size 1000000?

C

   (f) You know that algorithm B runs in exponential time $\Theta(10^n)$. If your computer can process a problem of size 1000 in one year using an implementation of this algorithm, what size problem would you expect to be able to solve in one year with a computer 100 times faster?

D

Student Name: _____ Student ID: _____

(g) I am thinking of a well-known algorithm (***-sort) that is stable, in-place, and runs in linear time in the best case. What is ***?

B

(h) If, in a given computing environment, data moves are very expensive and comparisons are cheap, which sorting method is likely to be best for a medium-large file?

A

(i) If your life depended on correctly sorting data in a reasonable time and you had very little memory available in your application, your best choice would be

E

(j) The number of inversions in the permutation 135246 is

B

(k) The average running time of quickselect when looking for the median of a list of size n is of order

E

Student Name: _____ Student ID: _____

3. Consider the recurrence relation $t(n) = t(\lfloor \frac{n}{2} \rfloor) + t(\lceil \frac{n}{2} \rceil) + \lg n$, with $t(1) = 0$.

   Assume that $n = 2^k$ and derive an exact closed formula for $t(n)$. What is the asymptotic growth rate of $t(n)$ for such values of n?

We replace n by 2^k and $t(n)$ by $u(k)$. We get $u(k) = 2u(k-1)+k$. Iterating, it follows that $u(k) = 2^k u(0) + \sum_{i=0}^{k}(k-i)2^i$. This simplifies to $\sum_{j=0}^{k} j2^{-j}$ but simplifying further is not so easy with elementary methods. It may be easier to compute this by induction using the "bottom-up" method. The first few terms are $0, 1, 4, 11, 26, 57$ and it is not too hard to guess that $u(k) = 2^{k+1} - k - 2$. We can prove this by induction (full details not required in the test). Thus $t(n) = 2n - \lg n - 2$ for $n \geq 1$ and so $t(n) \in \Theta(n)$ provided n is a power of 2.

[10 marks]

Student Name: _____ Student ID: _____

Section B: Graph algorithms

4.

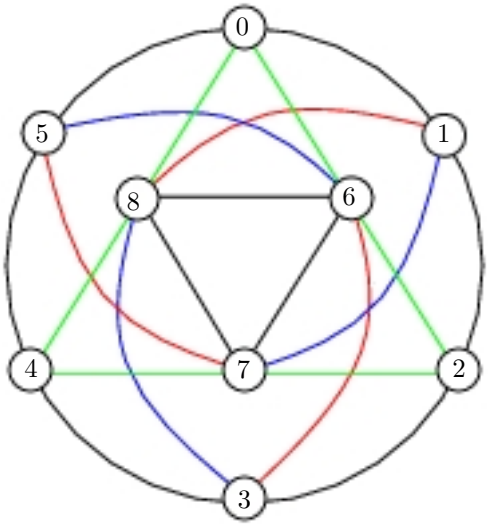

Consider the following graph.

(a) What is the order of the graph? [1 mark]

9

(b) What is the size of the graph? [1 mark]

21

(c) What is the degree of vertex 0 of the graph? [1 mark]

4

(d) What is the diameter of the graph? [2 marks]

2

(e) What is the girth of the graph? [2 marks]

3

Student Name: _____ Student ID: _____

(f) What is the radius of the graph? [2 marks]

2

(g) Write the adjacency lists representation of this graph. [2 marks]

9 – optional order of graph
1 5 6 8
0 2 7 8
1 3 6 7
2 4 6 8
3 5 7 8
0 4 6 7
0 2 3 5 7 8
1 2 4 5 6 8
0 1 3 4 6 7

(h) Write the adjacency matrix representation of this graph. [2 marks]

9 – optional order of graph
0 1 0 0 0 1 1 0 1
1 0 1 0 0 0 0 1 1
0 1 0 1 0 0 1 1 0
0 0 1 0 1 0 1 0 1
0 0 0 1 0 1 0 1 1
1 0 0 0 1 0 1 1 0
1 0 1 1 0 1 0 1 1
0 1 1 0 1 1 1 0 1
1 1 0 1 1 0 1 1 0

Student Name: _____ Student ID: _____

(i)

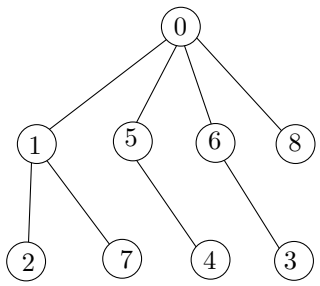

Illustrate BFS on the graph starting from vertex 0 and draw the BFS tree, with the usual rule that when faced with a choice we take the lowest labeled vertex. [4 marks]

(j) Illustrate DFS on the graph and draw the DFS tree (with seen/done times) starting from vertex 0, with the usual rule that when faced with a choice we take the lowest labeled vertex. [4 marks]

0 – 1 – 2 – 3 – 4 – 5 – 6 – 7 – 8 – 9
seen: 1 2 3 4 5 6 7 8 9 10
done: 20 19 18 17 16 15 14 13 12 11

Student Name: _____ Student ID: _____

5.

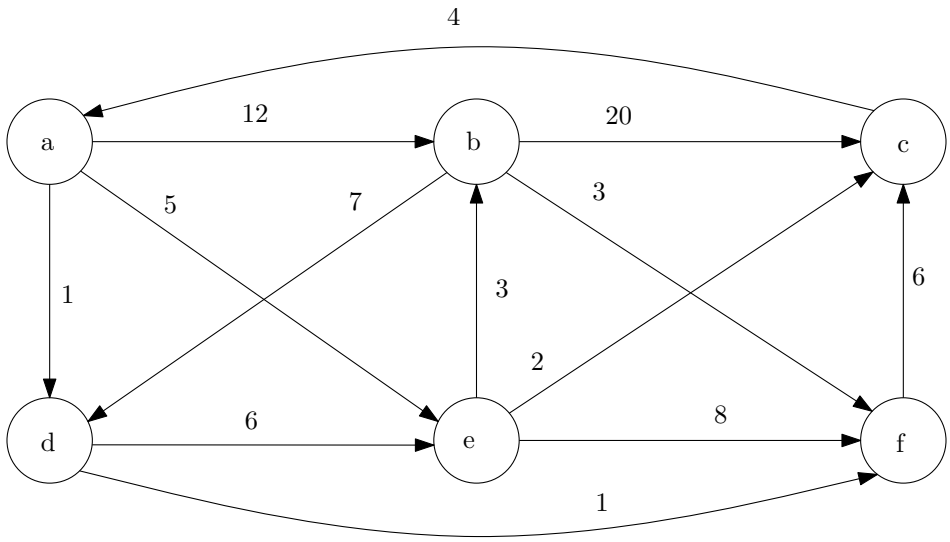

Consider the following edge-weighted digraph.

Illustrate Dijkstra's single-source shortest paths algorithm starting from node a by filling out the remaining entries of the following table. [6 marks]

Black nodes S	Distance to nodes (from node a) a	b	c	d	e	f
a	0	12	∞	1	5	∞
a, d	0	12	∞	1	5	2
a, d, f	0	12	8	1	5	2
a, d, f, e	0	8	7	1	5	2
a, d, f, e, c	0	8	7	1	5	2
a, d, f, e, c, b	0	8	7	1	5	2

Student Name: _____ Student ID: _____

6.

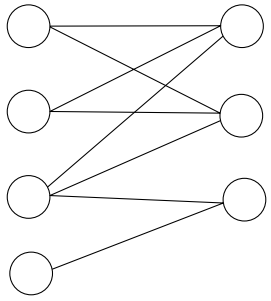

Give an example of a bipartite graph with 7 vertices, 8 edges and diameter 4. Justify your answer. [3 marks]

Student Name: _____ Student ID: _____

Overflow page 1

Student Name: _____ Student ID: _____

Overflow page 2