CompSci 101 FC 2001
Terms Test Answers

Question 1 (10 marks)

Part A (5 marks)

The contents of a simple HTML file is given below. The page contains an applet called `Test`, which has been compiled, and the class file for this applet is in the same directory as this HTML file.

The HTML contains 5 errors. Locate each of the 5 errors in the HTML below, and write the correction underneath the line with the error. You will lose marks for making unnecessary changes.

```
~~<hmlt>~~
<html>

<head>

<title>Terms Test</title>

~~<head>~~
</head>

<body>

<h1>Here is an applet:</h1>

<applet ~~class~~="Test.class" width=100 height=100></applet>
        code

What do you think?

<hr>

The answers to the test can be
found <a   = "http://www.cs.auckland.ac.nz/ans.html">here</a>.
      href

</body>

</html>
```

(5 marks)

Part B (5 marks)

There are 5 syntax errors in the following code. Locate each of the errors in the code below, and write the correction in the space provided underneath the line with the error. You will lose marks for making unnecessary changes.

```
import java.awt.*;
import java.applet.*;
/**
Check for syntax errors
@author Department of Computer Science
@version 30 April 2001
//
*/

public class CoinToss extends applet {
                              Applet

   public void init () {

      int rand == (int)(Math.random * 3);
               =             random()

      if (rand == 1)
         System.out.println("Heads");
      else if (rand == 2)
         System.out.println("Tails");
      else
         System.out.println("On its side!")
                                          ;

   }

}
```

(5 marks)

Question 2 (15 marks)

Part A (5 marks)

Complete the code segment below so that it prints out a random number between 10 and 20 inclusive. That is, the smallest possible random number will be 10, and the largest possible random number will be 20.

```
public void init() {

    int randomNumber;

    randomNumber = (int)(Math.random() * 11) + 10;

    System.out.println(randomNumber);
}
```

(5 marks)

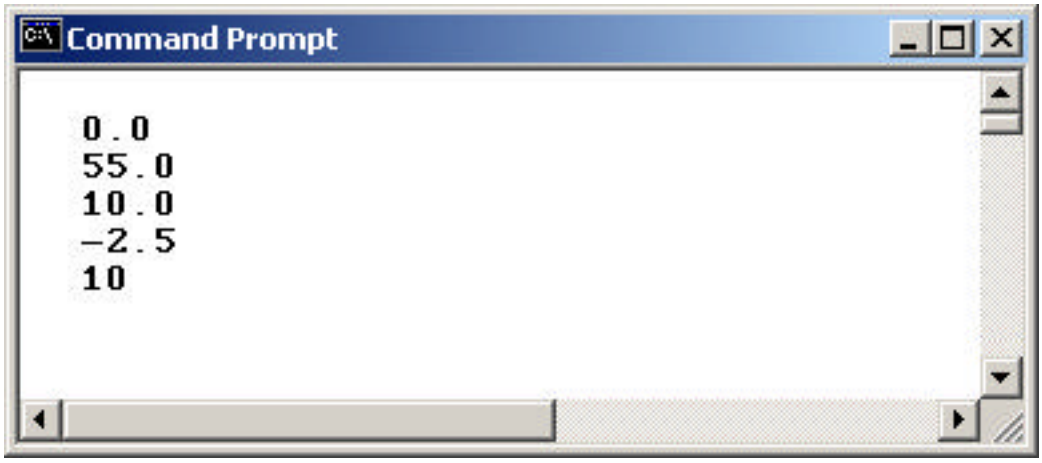

Part B (10 marks)

What is the output of the following code segment:

```
int i;
double d;

i = 5;
d = 5;

System.out.println(i - d);
System.out.println(i + (d + ""));
System.out.println((i + d) + "");

System.out.println((int)(i * d) / (i + d) - i);
System.out.println((int)d + i);
```

(10 marks)

Question 3

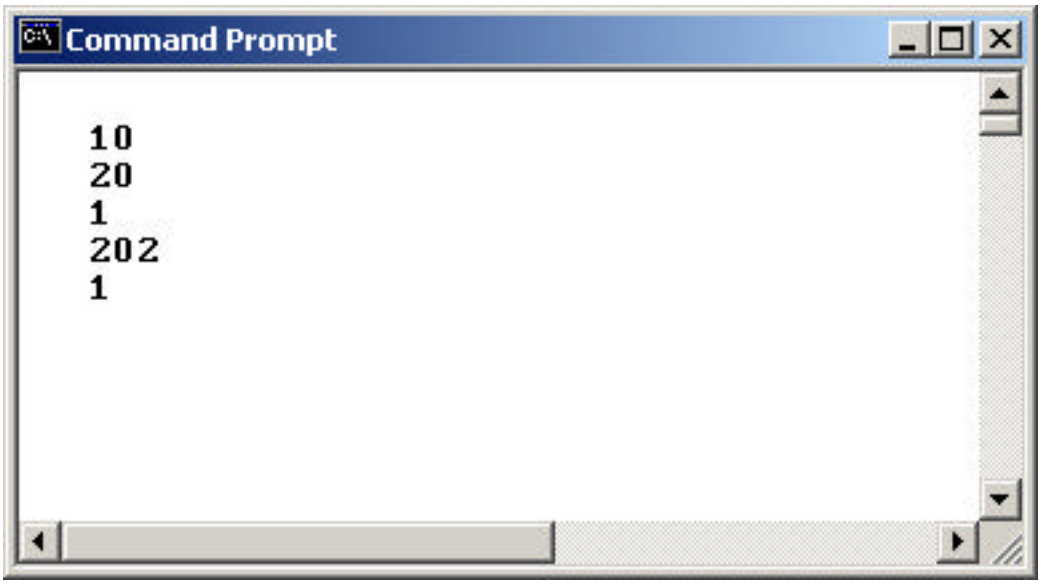

(5 marks)

What is the output from the following program?

```
import java.awt.*;
import java.applet.*;

public class Variables extends Applet {
     int aInt = 1;
     int bInt = 2;
     int cInt = 0;

     public void paint(Graphics g) {
          int aInt = 200;
          System.out.println(aInt + bInt);
          System.out.println(cInt);
     }

     public void init() {
          int aInt = 10;
          int bInt = 20;
          cInt++;
          System.out.println(aInt);
          System.out.println(bInt);
          System.out.println(cInt);
     }

}
```

(5 marks)

Question 4 (10 marks)

Part A (5 marks)

Evaluate the following boolean expressions to `true` or `false`.

```
int i = 10;
int j = 20;
int k = 30;
```

i) `(!(i <= 10) || ((k - j) != i))`

false

ii) `i + k < 35 || k < j + i || j < k`

true

(5 marks)

Part B (5 marks)

Write a boolean expression for the following descriptions, where *value* is an integer variable.

i) *value* is greater than 31 and *value* is not equal to 37

(value > 31) && (value != 37)

ii) *value* is even or *value* is equal to 13 or *value* is greater than 17

(value % 2 == 0) || (value == 13) || (value > 17)

(5 marks)

Question 5

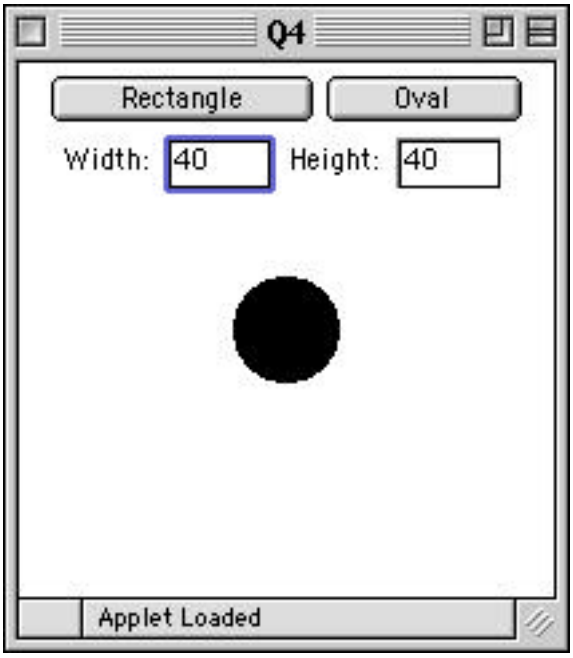

(15 marks)

You need to complete the `paint()` method for an applet which draws ovals and rectangles centred at (100, 100).

When the applet first starts, the `TextFields` both have the value 40. A filled oval is drawn with a width of 40 and a height of 40, and with its centre at (100, 100). The screen shot to the right shows the applet when it first starts. The applet window is 200 pixels wide and 200 pixels high:

The user can change the size of the shape by entering new width or height values in the `TextFields`. The new shape is drawn when one of the two buttons is pressed, and is always centred at (100, 100).

The shape will either be drawn in outline or filled in according to the following rule: if the sum of the width and height values is an even number, then the shape is drawn filled in. If the sum of the width and height values is an odd number, then the shape is drawn in outline. When the applet first starts, the oval is drawn filled in because the sum of the width and height values is 80, which is even.

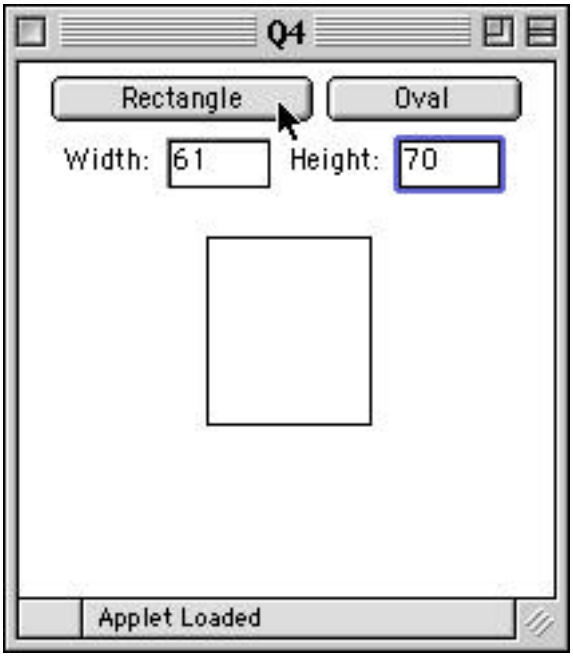

For example, if the user changes the width and height values to 61 and 70 respectively, and then presses the "Rectangle" button, the rectangle is drawn in outline, with its centre still at (100, 100). This is shown in the screen shot below:

Whenever either of the two `Buttons` is pressed, the values from the `TextFields` must be examined to work out where to draw the shape and whether to draw the shape filled in or in outline.

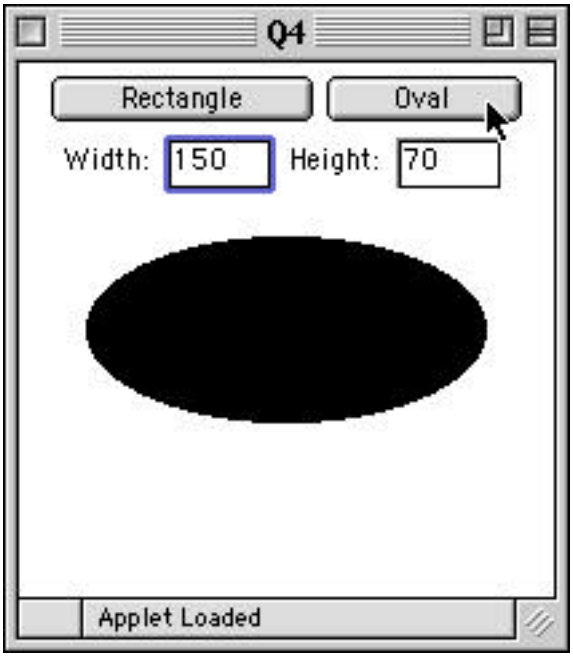

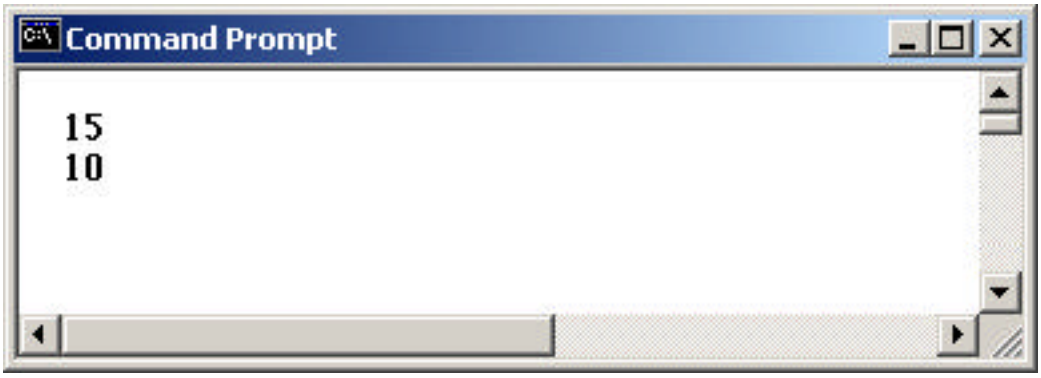

If the user changes the width from 61 to 150, and then presses the "Oval" button, the oval is drawn filled in because the sum of the width and height values is even. This is shown in the screen shot below:

Here is the source code for the applet. You must complete the `paint()` method in the space provided:

```
import java.awt.*;
import java.applet.*;
import java.awt.event.*;

public class Q4 extends Applet implements ActionListener {
Button bRect, bOval;
TextField tWidth, tHeight;
boolean isRect;

public void init() {
     isRect = false;
     bRect = new Button("Rectangle");
     bOval = new Button("Oval");
     bRect.addActionListener(this);
     bOval.addActionListener(this);
     tWidth = new TextField("40");
     tHeight = new TextField("40");
     add(bRect);
     add(bOval);
     add(new Label("Width:"));
     add(tWidth);
     add(new Label("Height:"));
     add(tHeight);
}

public void actionPerformed(ActionEvent e) {
     if (e.getSource() == bRect)
          isRect = true;
     else
          isRect = false;
     repaint();
}
```

```
    public void paint(Graphics g) {

      int width = Integer.parseInt(tWidth.getText());
      int height = Integer.parseInt(tHeight.getText());

      if ((width + height) % 2 == 0)
           if (isRect)
                g.fillRect(100 - width/2, 100 - height/2, width, height);
           else
                g.fillOval(100 - width/2, 100 - height/2, width, height);
      else
           if (isRect)
                g.drawRect(100 - width/2, 100 - height/2, width, height);
           else
                g.drawOval(100 - width/2, 100 - height/2, width, height);

    }
}
```

(15 marks)

Question 6 (15 marks)

Part A (10 marks)

What is the output from the following program?

```
import java.applet.*;

public class Print extends Applet {

     public void init() {
          int a;
          int b;
          a = 10;
          b = 5;
          printTwo(b, a, 15);
     }

     private void printTwo(int a, int b, int c) {
          printOne(a, b, c);
          printOther(a, b, c);
     }

     private void printOne(int x, int y, int z) {
          int one;
          if (x >= y)
               one = x;
          else
               one = y;
          if (one < z)
               one = z;
          System.out.println(one);
     }

     private void printOther(int i, int j, int k) {
          if (j <= i && i <= k)
               System.out.println(i);
          else if (i <= j && j <= k)
               System.out.println(j);
          else
               System.out.println(k);
     }
}
```

(10 marks)

Part B (5 marks)

What is the output from the following program?

```
import java.applet.*;

public class Maths extends Applet {

     public void init() {
          int a;
          int b;
          int c;
          a = 5;
          b = 3;
          a = first(a, b);
          c = second(b, a);
          System.out.println(a);
          System.out.println(b);
          System.out.println(c);
     }

     private int first(int x, int y) {
          return x+y;
     }

     private int second(int y, int x) {
          return x-y;
     }
}
```

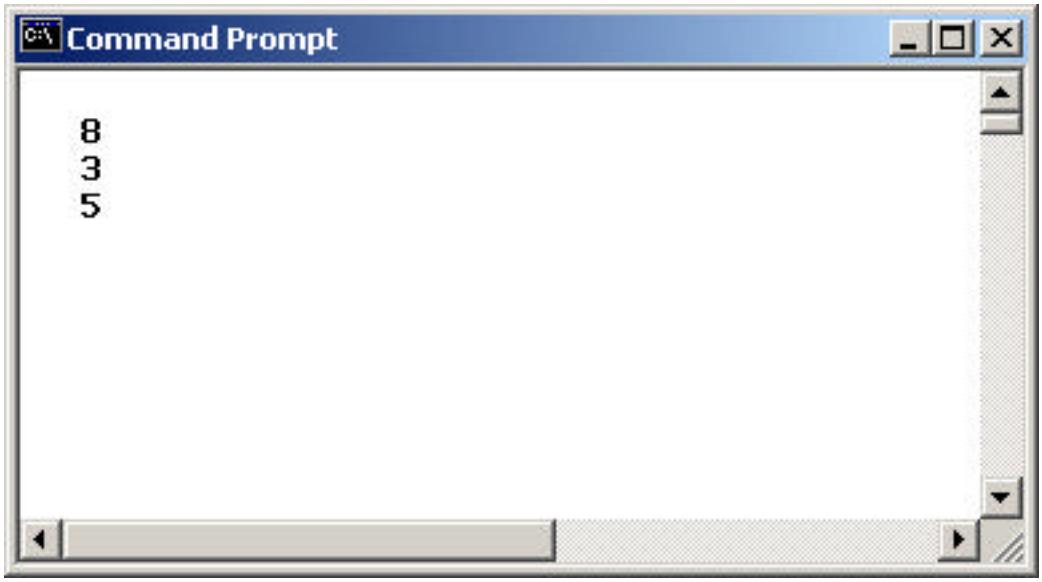

(5 marks)

Question 7 (10 marks)

Part A (5 marks)

Consider the following `switch` statement:

```
switch(who) {
case 1:
case 2:
     System.out.println("For Mum");
     break;
case 3:
case 4:
     System.out.println("For Dad");
}
```

Which of the two following code segments is equivalent to the `switch` statement above? (In other words, which one gives exactly the same output for all possible values of `who`?) Place a tick in the box next to the equivalent code segment.

a)
```
if (who == 1 || who == 2)
     System.out.println("For Mum");
else if (who == 3 || who == 4)
     System.out.println("For Dad");
```

(a) ☑

b)
```
if (who == 1);
else if (who == 2)
     System.out.println("For Mum");
else if (who == 3);
else if (who == 4)
     System.out.println("For Dad");
```

(b) ☐

(5 marks)

Part B (5 marks)

Consider the following switch statement:

```
switch(dayOfWeek){
case 3:
     System.out.println("I go to a lab");
case 5: case 6:
     System.out.println("I go to a lecture");
     break;
default:
     System.out.println("I can stay at home");
}
```

What is the output if `dayOfWeek` has the value 3?

```
I go to a lab
I go to a lecture
```

What is the output if `dayOfWeek` has the value 4?

```
I can stay at home
```

What is the output if `dayOfWeek` has the value 5?

```
I go to a lecture
```

(5 marks)

Question 8 (10 marks)

Consider the following code for the definition of a `Face` class:

```
import java.awt.*;

public class Face {
     private int xPos;
     private int yPos;
     private int size;

     public Face() {
          xPos = 75;
          yPos = 0;
          size = 150;
     }

     public Face(int required) {
          if (required == 50) {
               xPos = 75;
               yPos = 30;
               size = 50;
          }
          else if (required == 100) {
               xPos = 0;
               yPos = 75;
               size = 100;
          }
          else if (required == 150) {
               xPos = 150;
               yPos = 75;
               size = 150;
          }
     }

     public Face(int x, int y) {
          xPos = x;
          yPos = y;
          size = 50;
     }

     public boolean equals(Face other) {
          return other.xPos == xPos && other.yPos == yPos
                                                && other.size == size;
     }

     private void drawEye(Graphics g, int xCentre, int yCentre) {
          g.fillOval(xCentre-size/8, yCentre-size/8, size/4, size/4);
     }

     public void draw(Graphics g) {
          g.setColor(Color.yellow);
          g.fillOval(xPos, yPos, size, size);
          g.setColor(Color.black);
          g.drawOval(xPos, yPos, size, size);
          drawEye(g, xPos + size/3, yPos + size/3);
          drawEye(g, xPos + size/3 + size/3, yPos + size/3);
          g.drawArc(xPos + size/2 - size/3, yPos + size/3 - size/6,
                                             size/3*2, size/3*2, 0, -180);
     }
}
```

Note that this `Face` class provides three constructors - one which takes no parameters, one which takes a single `int` parameter, and one which takes two `int` parameters.

Consider the following applet, `FaceTester`, which uses this `Face` class. The `init()` method is incomplete. Read the questions which follow this code for instructions on how to complete the `init()` method.

```
import java.awt.*;
import java.awt.event.*;
import java.applet.*;

public class FaceTester extends Applet {

     private Face face1, face2, face3, face4, face5;

     public void init() {
          face1 = new Face(50);
          face2 = new Face(100);
          face3 = new Face(150);
          face4 = new Face(100);
          face5 = face2;
          areTheyEqual();
     }

     public void paint(Graphics g) {
          face1.draw(g);
          face2.draw(g);
          face3.draw(g);
     }

     public void areTheyEqual(){
          if (face2.equals(face4))
               System.out.println("Same Face.");
          else
               System.out.println("Different Face.");
          if (face2.equals(face5))
               System.out.println("Same Face.");
          else
               System.out.println("Different Face.");
     }

  }
```

Part A (5 marks)

The `FaceTester` applet declares the following 5 instance variables of type `Face`:

```
private Face face1, face2, face3, face4, face5;
```

Complete the `init()` method of the `FaceTester` applet (in the space provided on the previous page) by writing code to construct 4 `Face` objects. You can use any of the constructors provided in the `Face` class on page 12. The faces you construct must have the correct sizes, and must be assigned to the variables as specified below:

a) `face1` – a face with diameter 50,
b) `face2` – a face with diameter 100,
c) `face3` – a face with diameter 150,
d) `face4` – another face with diameter 100.

The reference variable `face2` should now be pointing at a `Face` object.

e) Include code in the `init()` method to make the variable `face5` refer to the same `Face` object that `face2` refers to.

(5 marks)

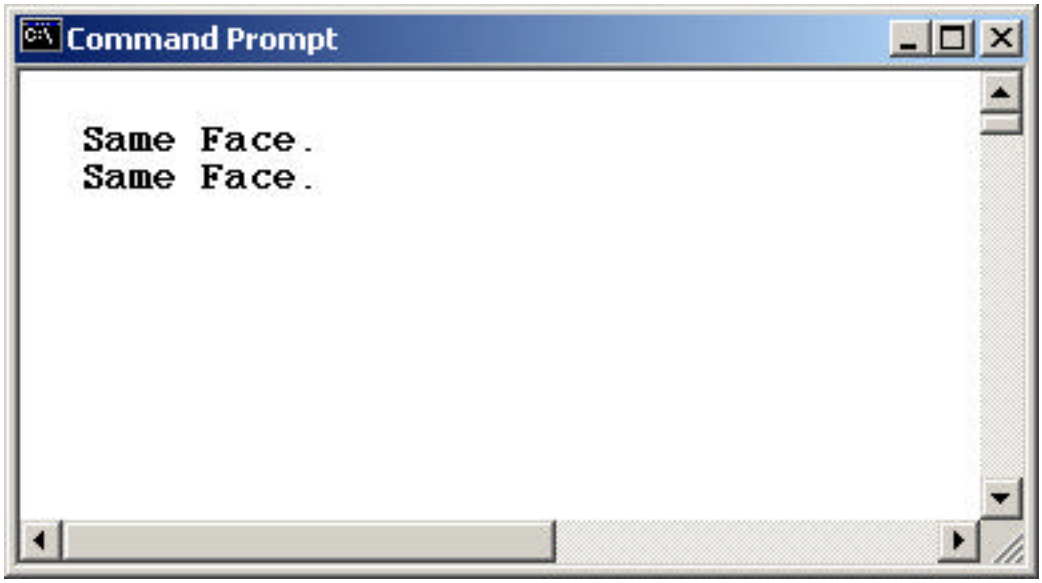

Part B (5 marks)

Now that the 5 variables `face1, face2, face3, face4` and `face5` refer to `Face` objects, what is the output of the method `areTheyEqual()` which is called from the `init()` method?

(5 marks)

Question 9

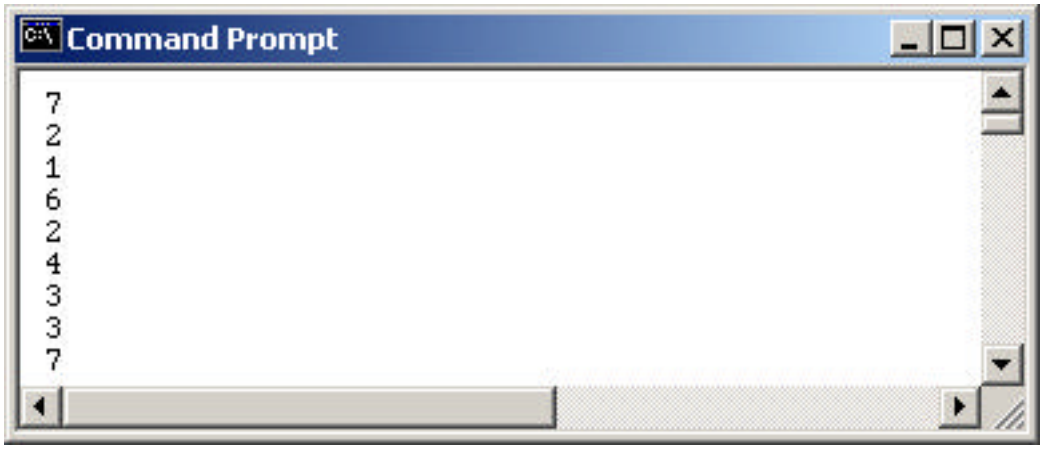

(10 marks)

Complete the `printLengths()` method below which is passed a Vector of `String`s as parameter and prints out the length of every `String` in the Vector on a separate line.

```
public void printLengths(Vector v) {
    int i = 0;
    while (i < v.size()) {
        String s = (String)(v.elementAt(i));
        System.out.println(s.length());
        i++;
    }
}
```

For example, consider the Vector `words`, which is created as follows :

```
Vector words;
words = new Vector();
words.addElement("success");
words.addElement("is");
words.addElement("a");
words.addElement("matter");
words.addElement("of");
words.addElement("luck");
words.addElement("ask");
words.addElement("any");
words.addElement("failure");
```

If this Vector is passed to the method `printLengths()` as below:

```
printLengths(words);
```

the output should be as follows:

(10 marks)